UNIVERSITY OF CAMBRIDGE INTERNATIONAL EXAMINATIONS
International General Certificate of Secondary Education

GEOGRAPHY **0460/22**

Paper 2 **October/November 2010**

INSERT

1 hour 30 minutes

READ THESE INSTRUCTIONS FIRST

This Insert contains Photographs A and B for Question 3 and Fig. 6 for Question 4.

This document consists of **4** printed pages.

DC (SM/SW) 23252/4
© UCLES 2010

UNIVERSITY of CAMBRIDGE
International Examinations

Photograph A for Question 3

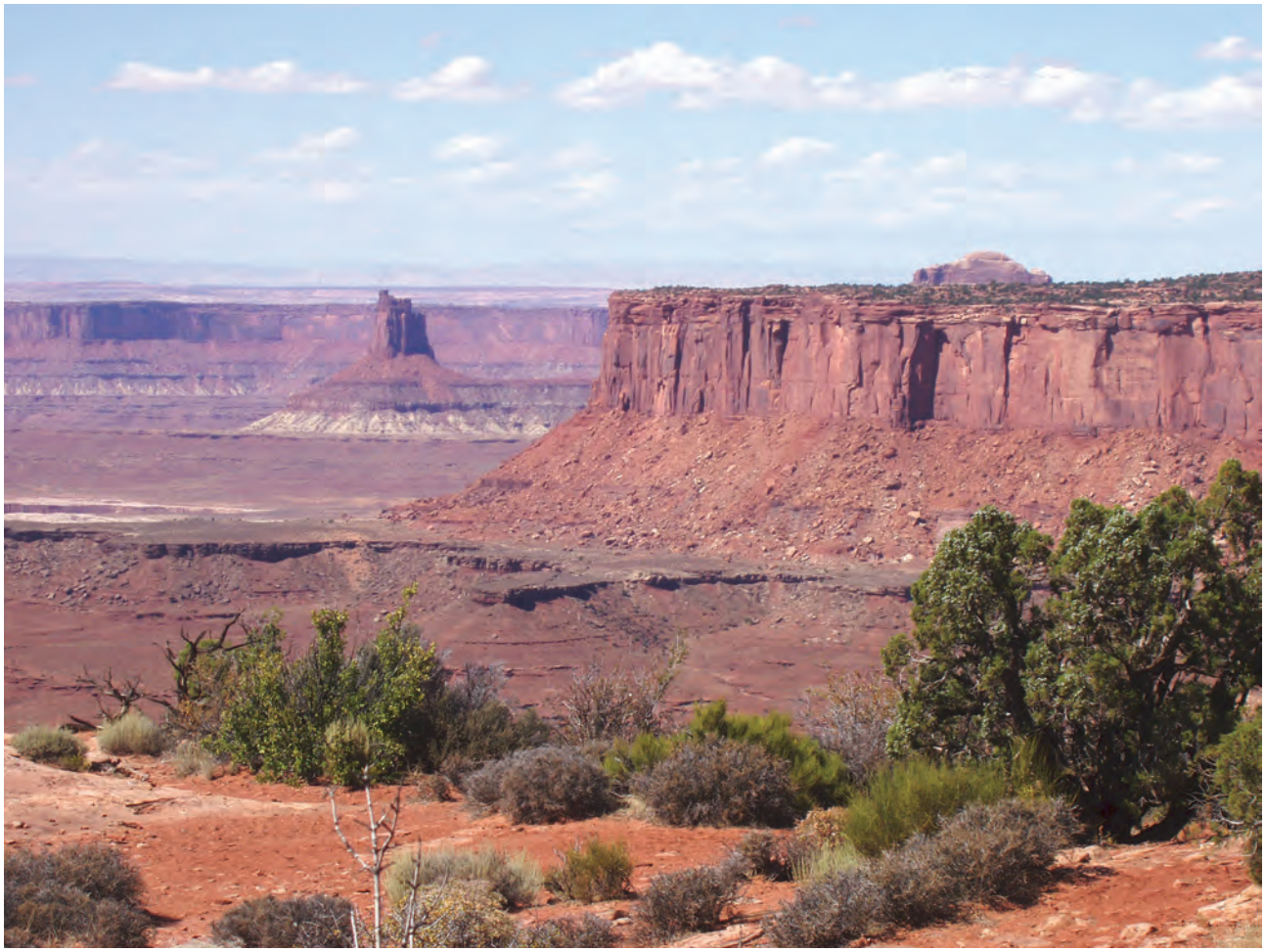

© UCLES 2010

Photograph B for Question 3

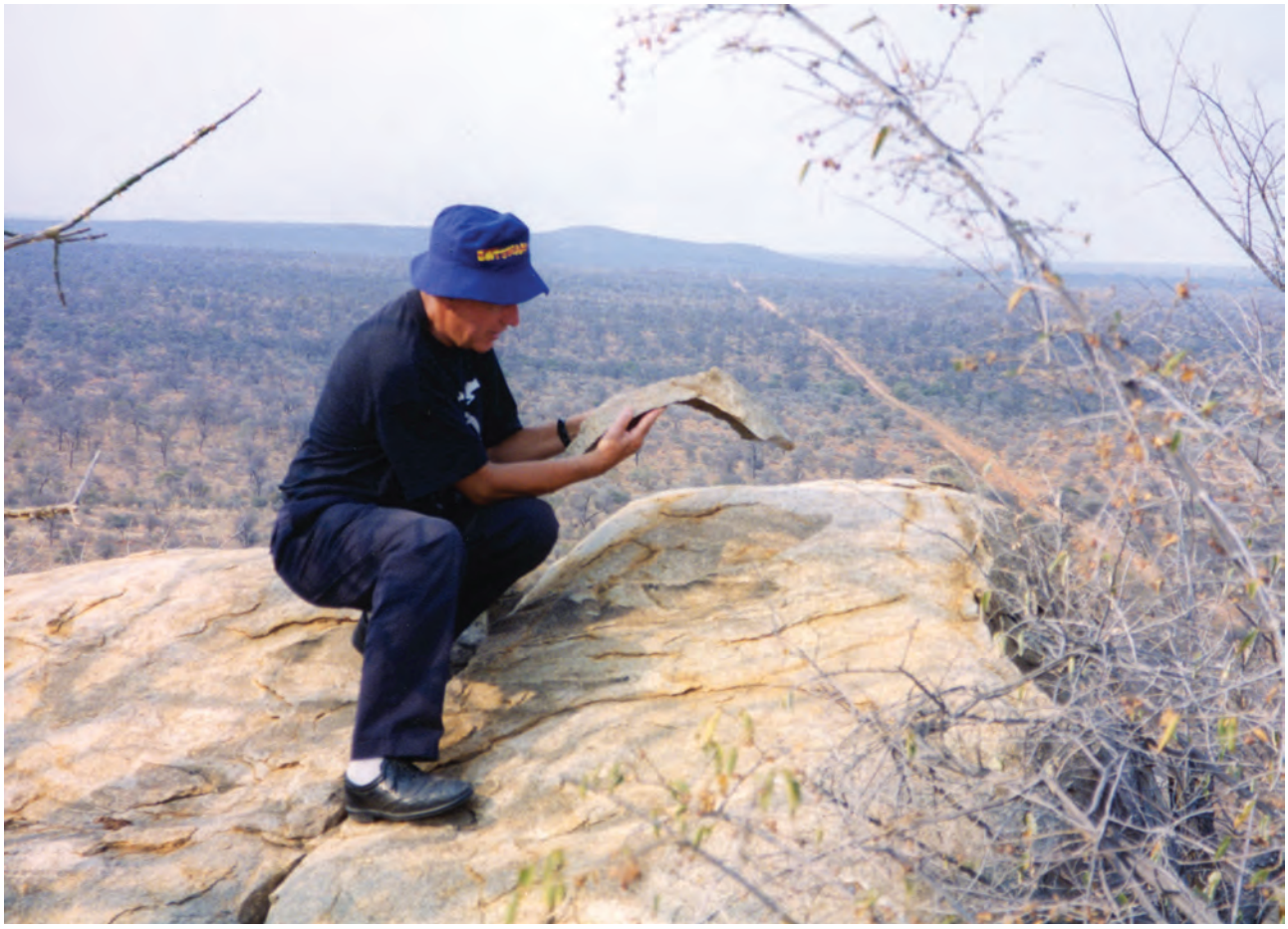

Fig. 6 for Question 4

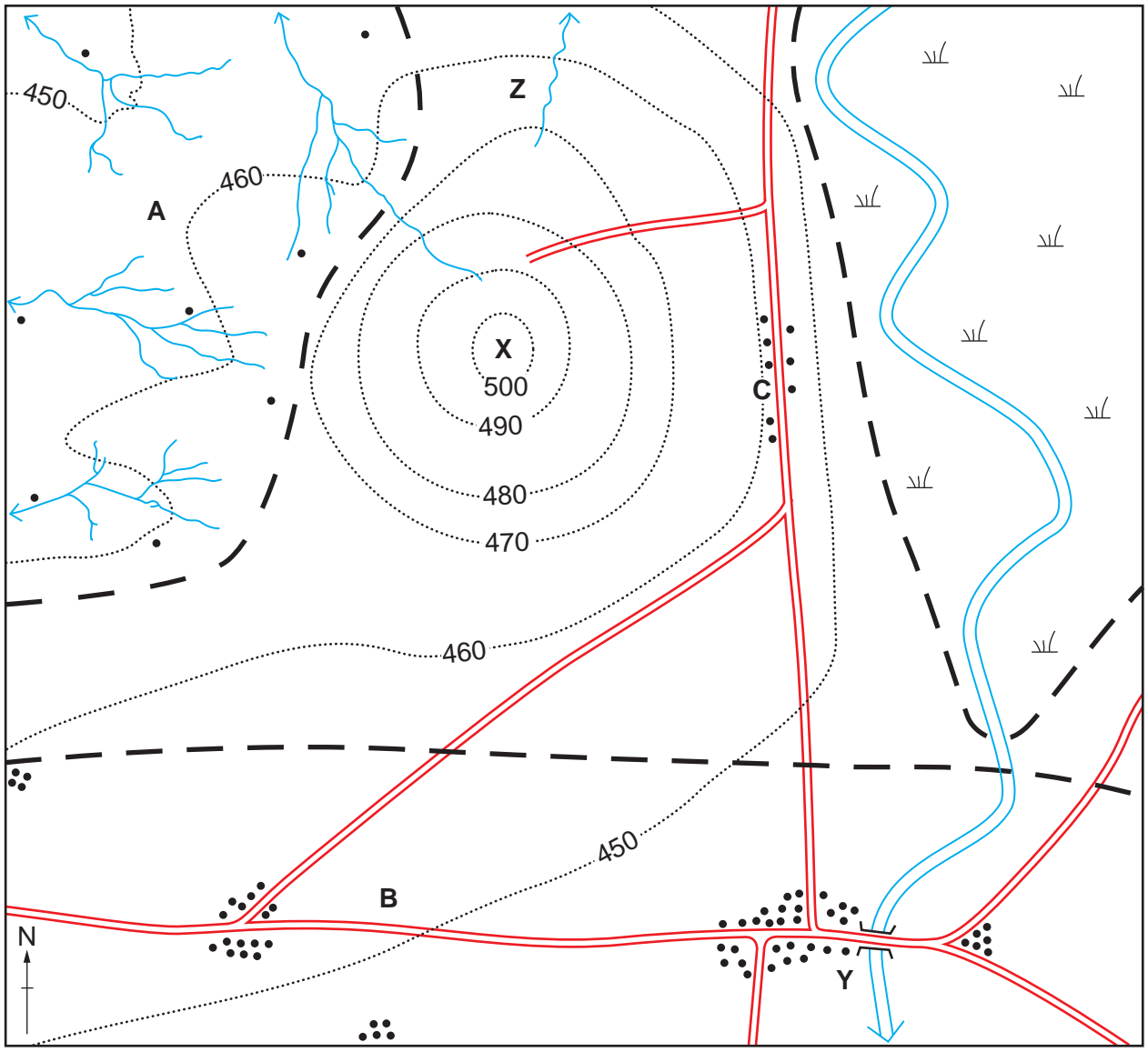

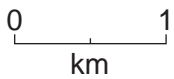

Key

- river
- stream
- marsh
- road with bridge
- building
- boundaries of areas **A**, **B** and marsh
- 470 contour with height in metres

University of Cambridge International Examinations is part of the Cambridge Assessment Group. Cambridge Assessment is the brand name of University of Cambridge Local Examinations Syndicate (UCLES), which is itself a department of the University of Cambridge.

© UCLES 2010